TASK CARDS & RESOURCE PACK FOR KG2 PARENTS

TERM 3, 2018

NUMERACY TEAM FOR SECRETARIAT

Counting & Recognising Numbers:
Resource 1

- Cut out the pictures of animals and numbers.
- Shuffle the cards.
- Match the number card to the animals.

Counting & Recognising Numbers:
Resource 2

- Shuffle the cards.
- Place them all number side up.
- Pick any card, turn it over, count how many dots, and find the matching number from the rest of the cards. Continue until you have used all the cards.

Counting & Putting Numbers in Order:
Resource 3

- Shuffle the cards.
- Ask child to put them in order from 1 to 5/10 and from 5/10 to 1.

Counting & Putting Numbers in Order:
Resource 3

- Put numbers in sequence
- Ask child to cover his/her eyes and remove one card. Which number is missing?

Counting & Putting Numbers in Order: Resource 3

- Put numbers in sequence
- Ask child to cover his/her eyes and swop two cards.
- Which numbers are in the wrong place?

Counting & Putting Numbers in Order: Resource 3

- Pick a number.
- Ask child: What is this number? What comes before? What comes after?
- Repeat using all numbers.

Counting & Understanding Numbers: Resource 3

- Pick a number.
- Ask child: What is this number? Can you show me this number using counters? How many do I have in all? What happens if I give you another counter? How many do you have now? So I more than … is …

Counting & Understanding Numbers: Resource 3

- Pick a number.
- Ask child: What is this number? Can you show me this number using counters? How many do I have in all? What happens if I take away I counter? How many do you have now? So I less than … is …

Comparing Numbers: Resource 3

- Pick 2 numbers.
- Ask child: What are these numbers? Can you show me these numbers using counters? Which number is bigger/smaller? How do we know? So …is bigger/smaller than …

Simple Story Sums: Resource 4

- Read and reason out stories together.
- Use counters to help you.
- You can also draw pictures to help you understand.

RESOURCE 1

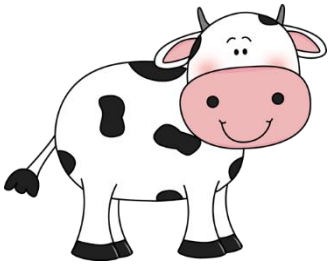

1

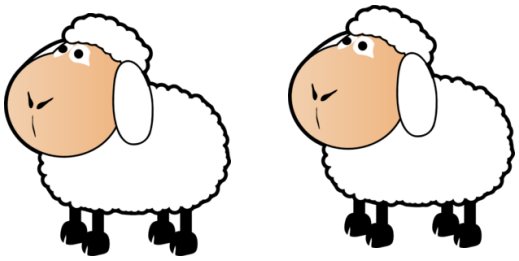

2

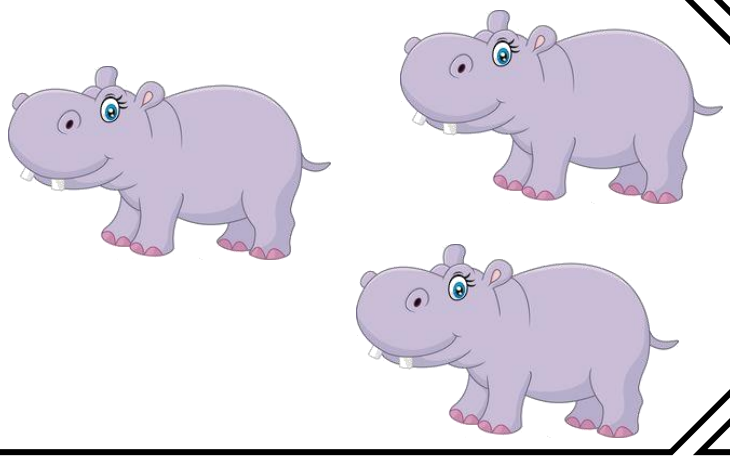

3

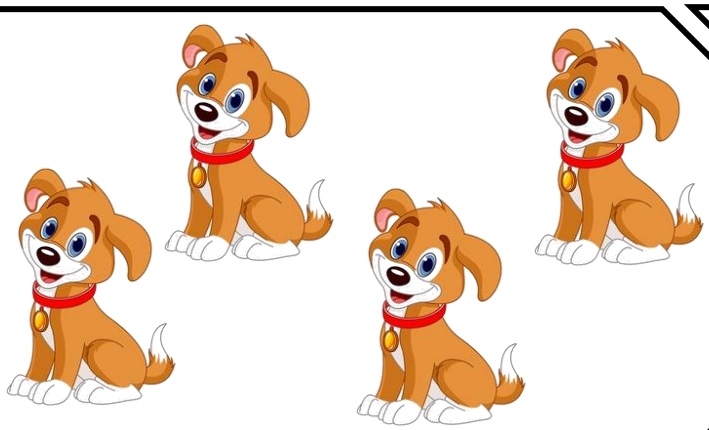

4

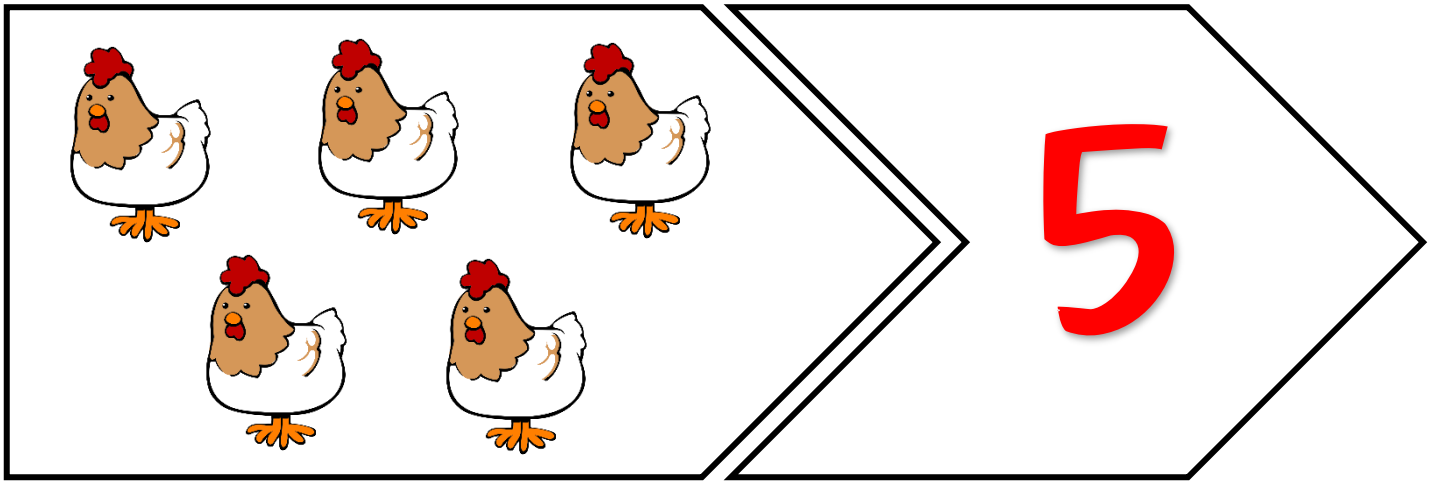
5

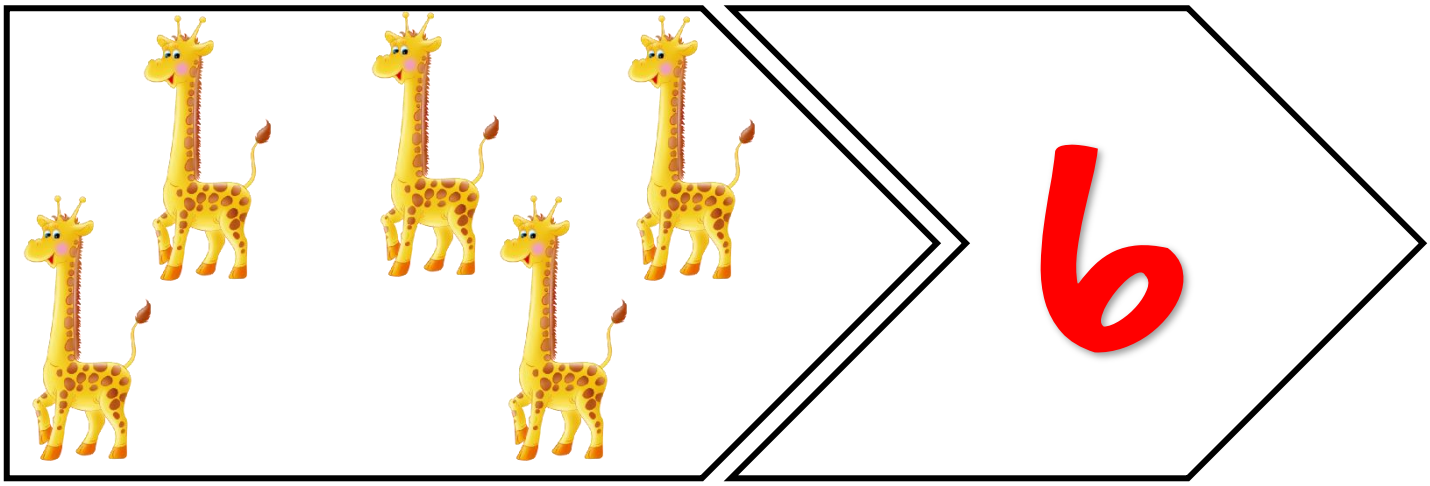
6

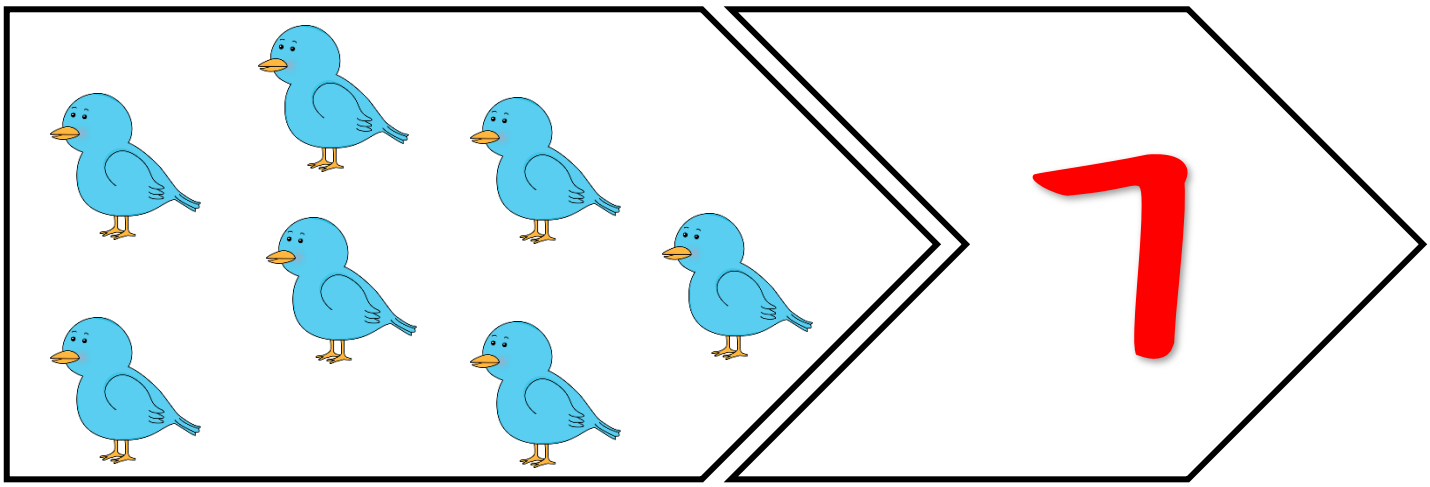
7

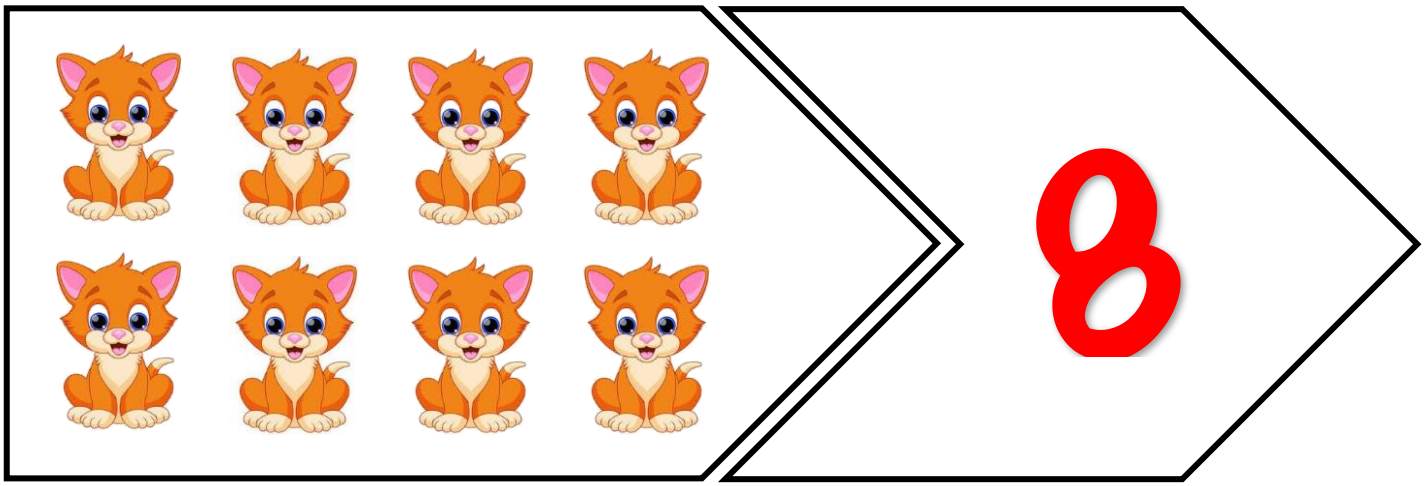
8

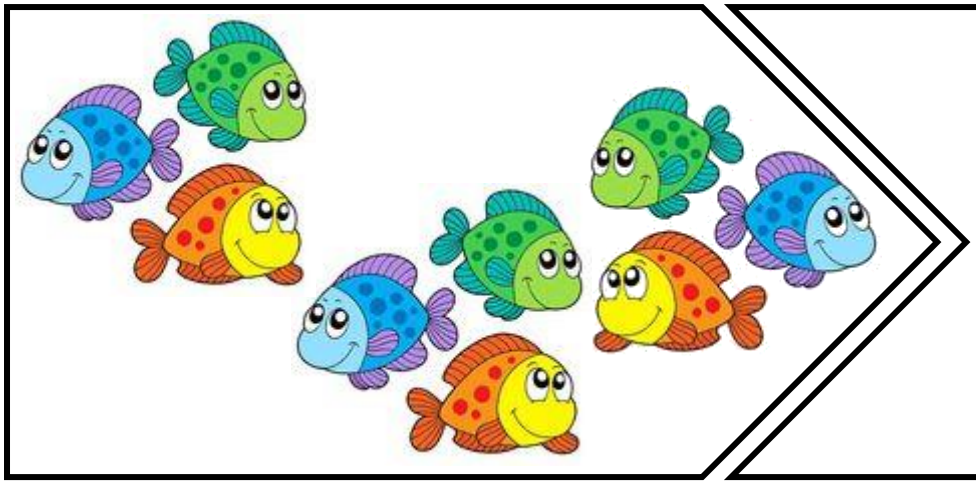

9

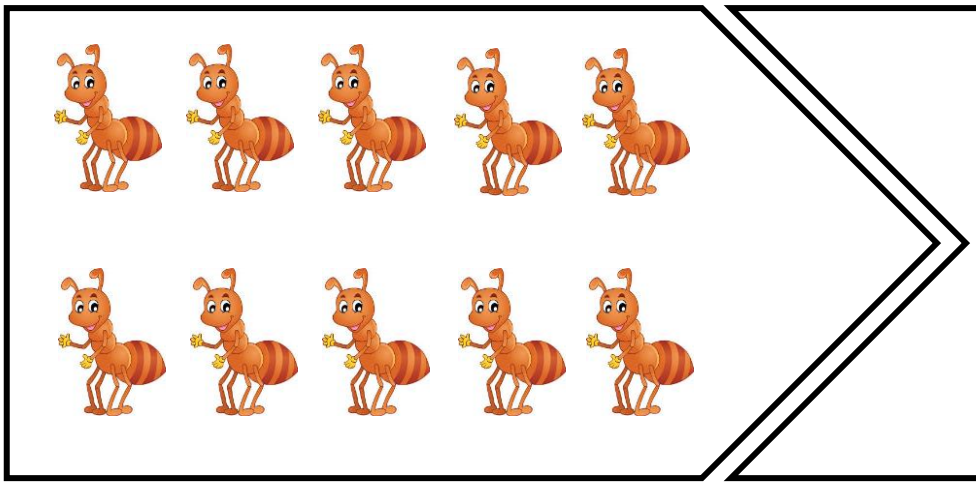

10

RESOURCE 2

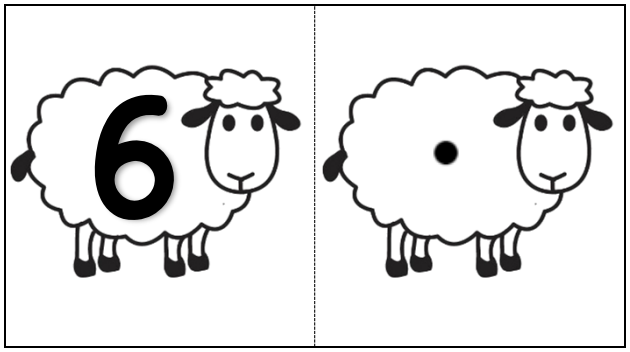

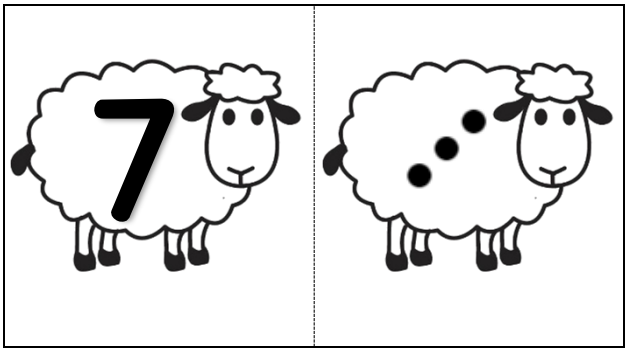

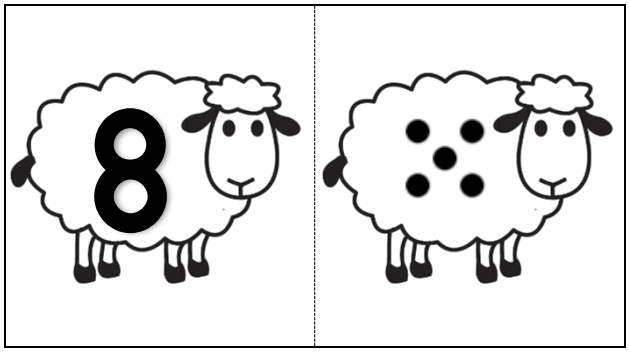

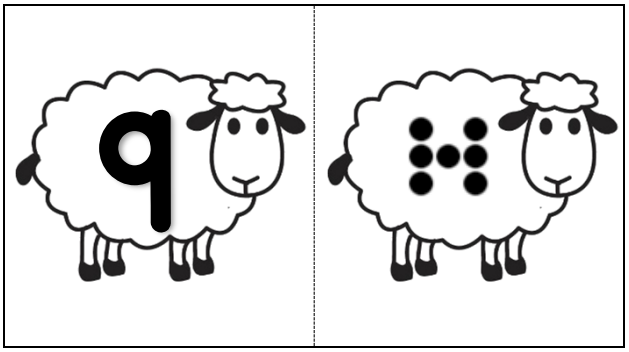

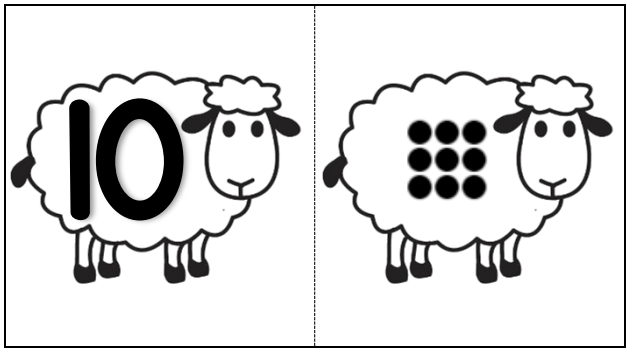

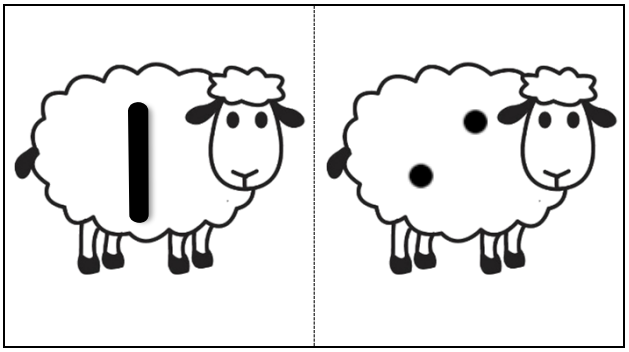

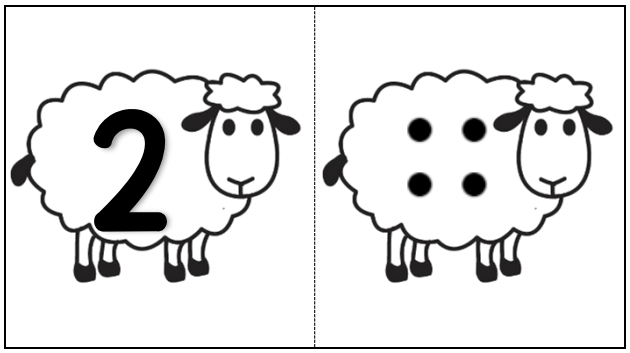

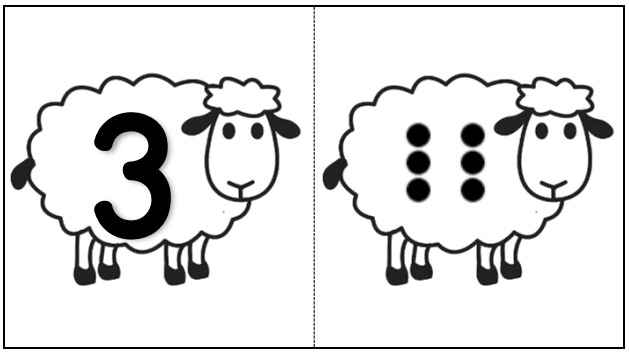

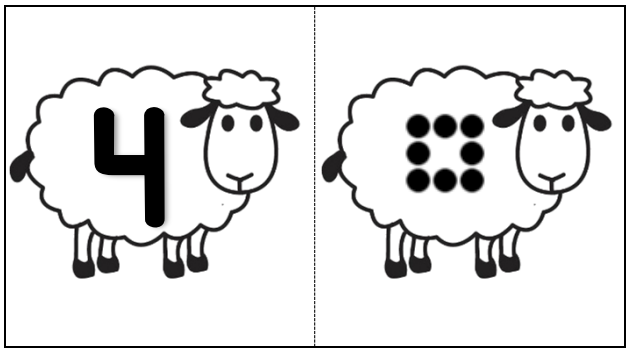

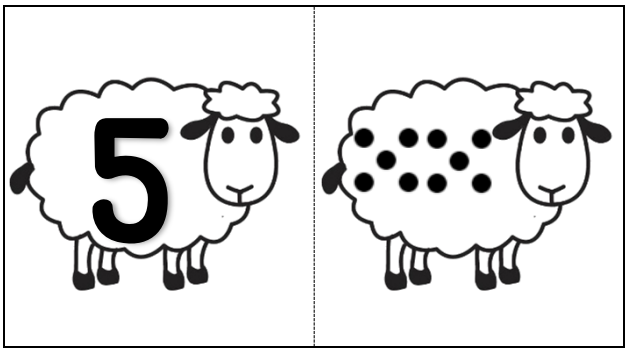

RESOURCE 3

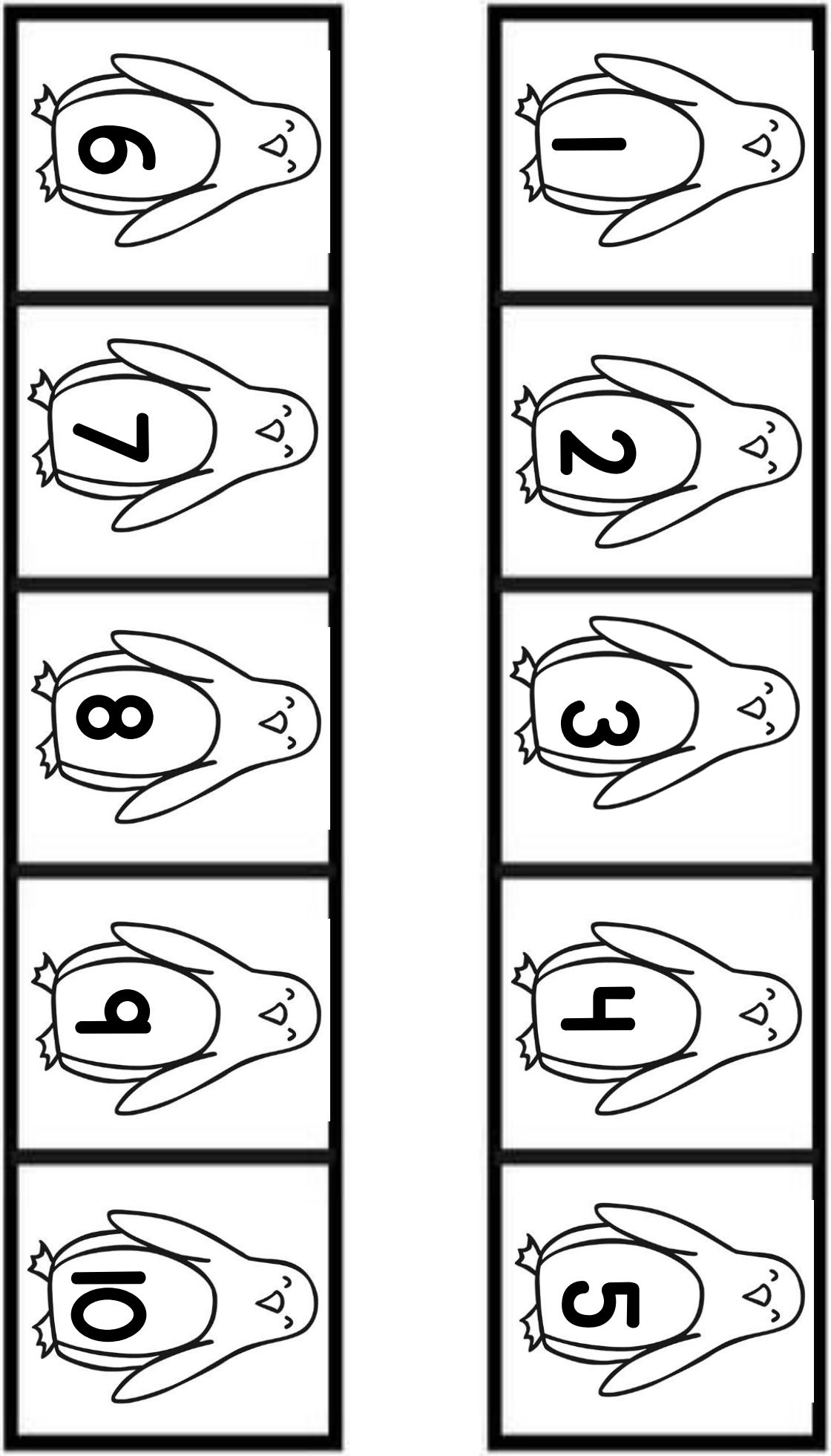

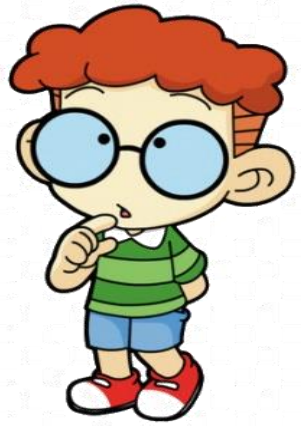

I have 2 dogs and 3 cats at home.

How many pets do I have in all?

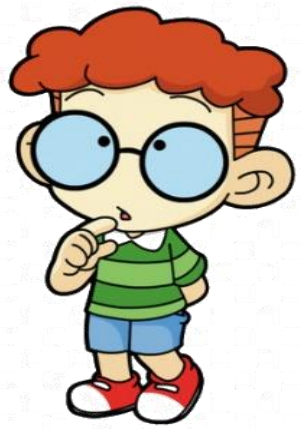

I see 1 black dog and 6 brown dogs.

How many dogs do I see in all?

I had 4 sweets and ate 1.

How many sweets do I have left?

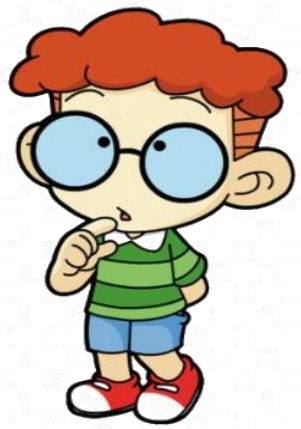

There are 7 birds on a tree and 2 flew away.

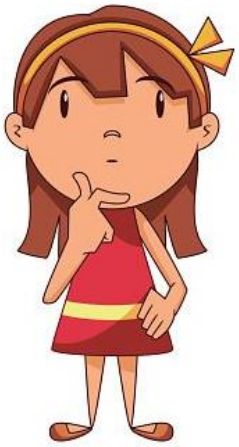

How many birds are left on the tree?

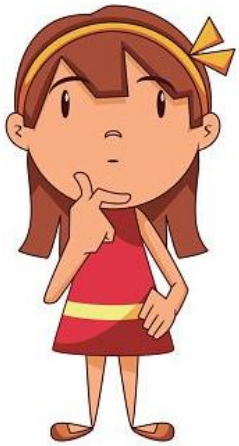

John has 10 cars and Jack has 8 cars.

Who has more?

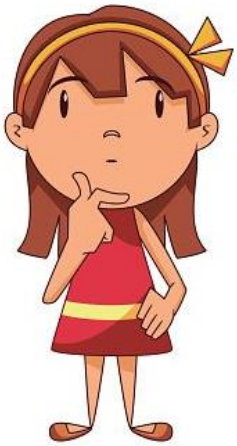

Jane has 9 stickers and Mary has 5.

Who has less?